Name _____

A∞Ω
MATH@TD

MCR3U

11U5 W24 – Sketching Sinusoidal Functions (practice, but I will be watching you work)

Sketch two cycles of each of the following functions. State: amplitude, period, phase shift and the central axis. Also state the ***range*** of each function. You may use whichever technique you like best ("transforming" a table of values or using the "division into quadrants" pattern).

1.

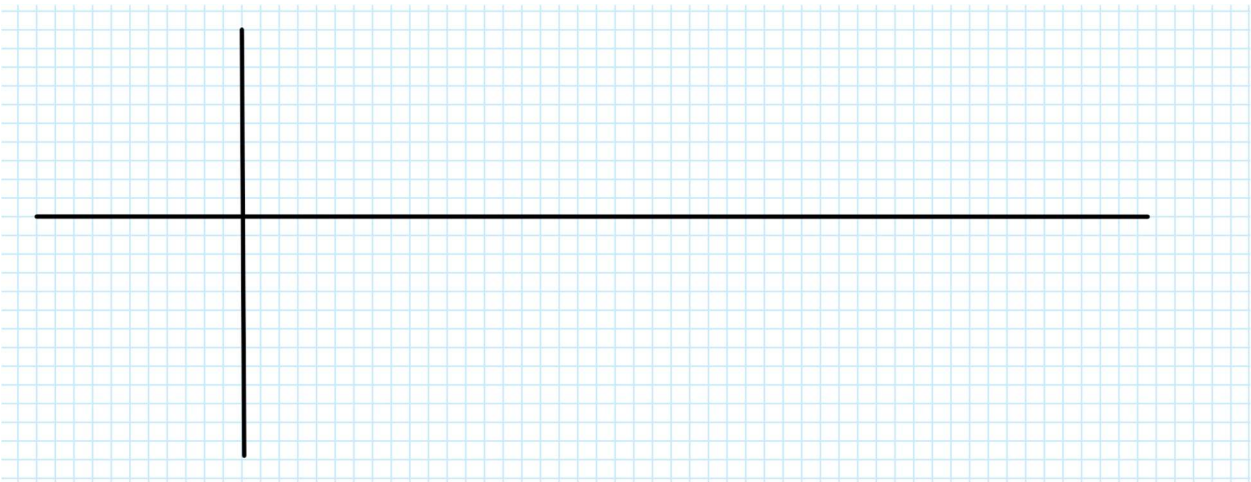

Sketch two cycles of $g(\theta) = 2\cos(\theta) - 4$

2.

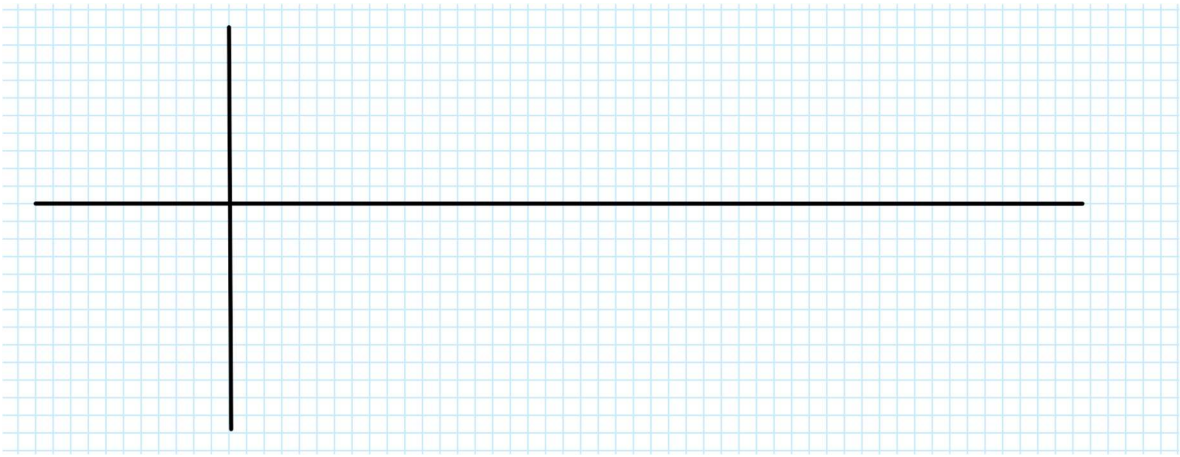

Sketch $f(x) = 2\sin(x - 30°) + 1$

3.

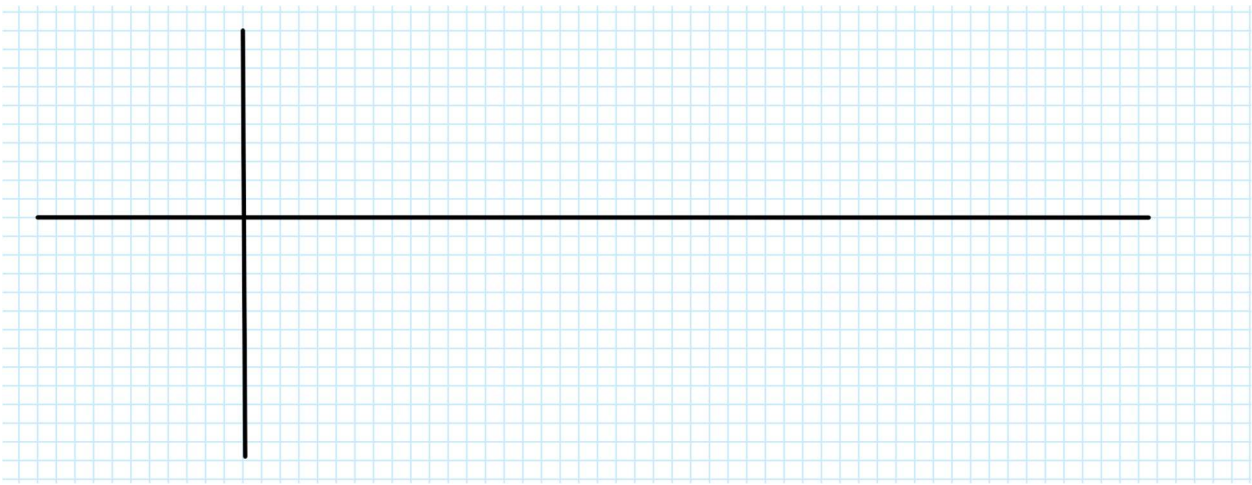

Sketch two cycles of $g(\theta) = 3\cos(2\theta) - 2$

4.

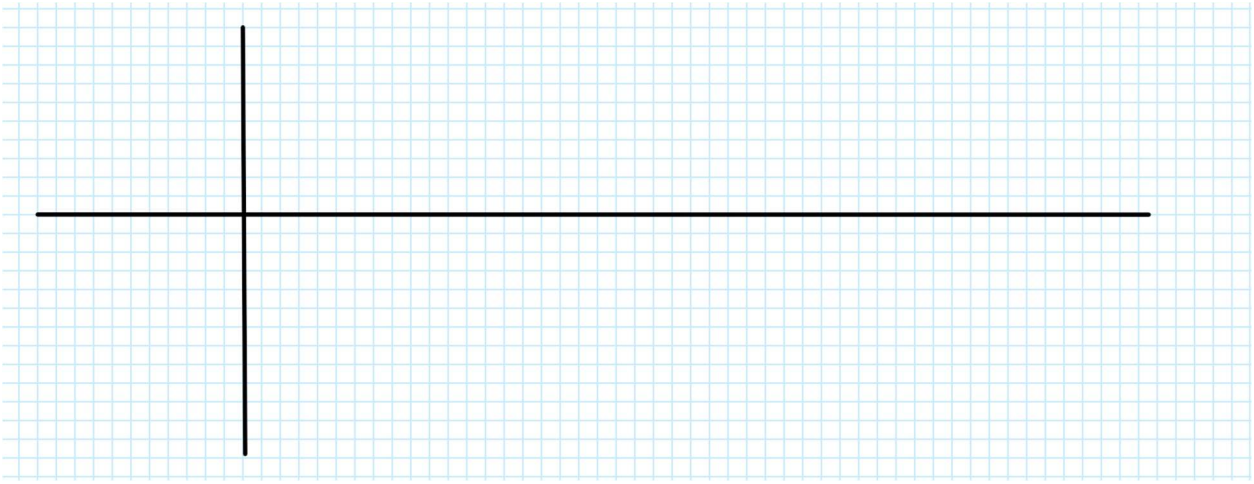

Sketch two cycles of $h(x) = -2.5\sin(3x + 180°) + 3$